第二单元 检测卷

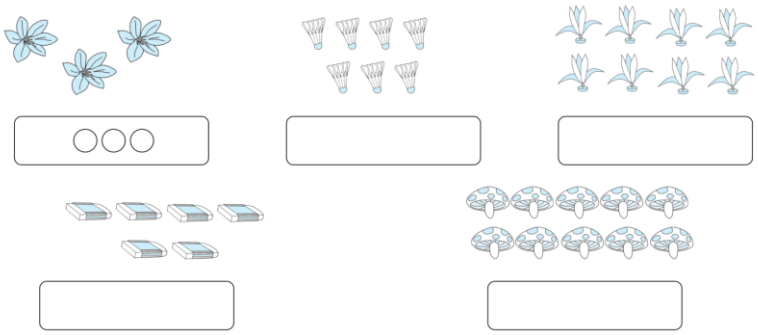

一、数一数，照样子在 □ 里面画“○”。(20 分)

二、最高的画“△”，最矮的画“○”。(10 分)

1.

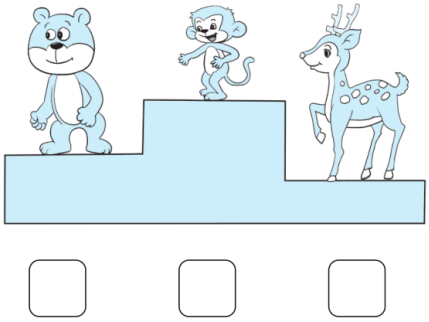

2.

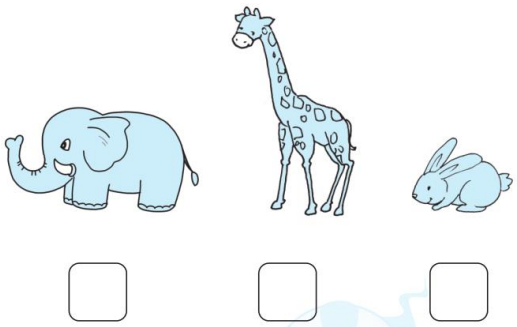

三、把数量相等的连起来。(15 分)

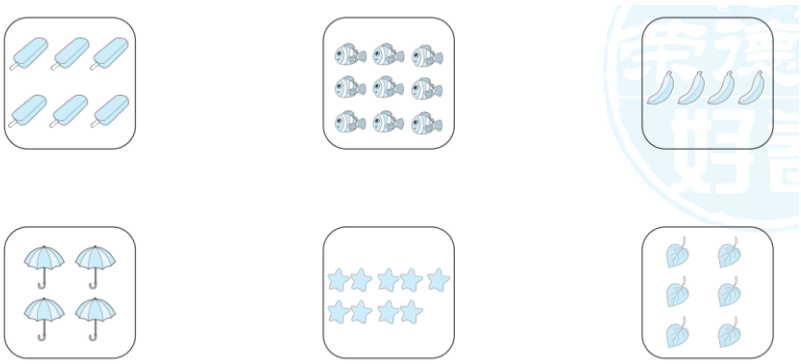

四、重的画“√”，轻的画“◯”。(10 分)

1. 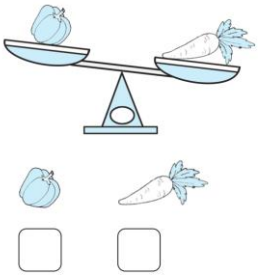

2. 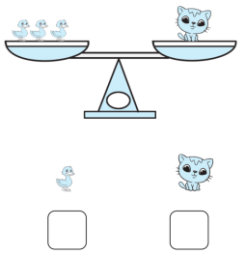

五、有几个△，就给几个◯涂色。(10 分)

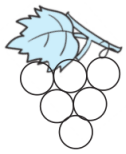	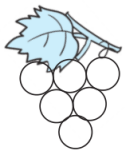	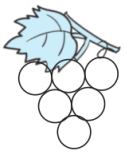	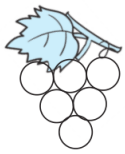	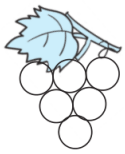
△△	△△△	△△△△	△△△△△	

六、最短的画“√”，最长的画“◯”。(7 分)

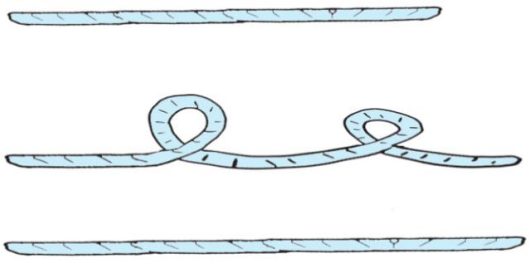

七、照样子，圈一圈。(28 分)

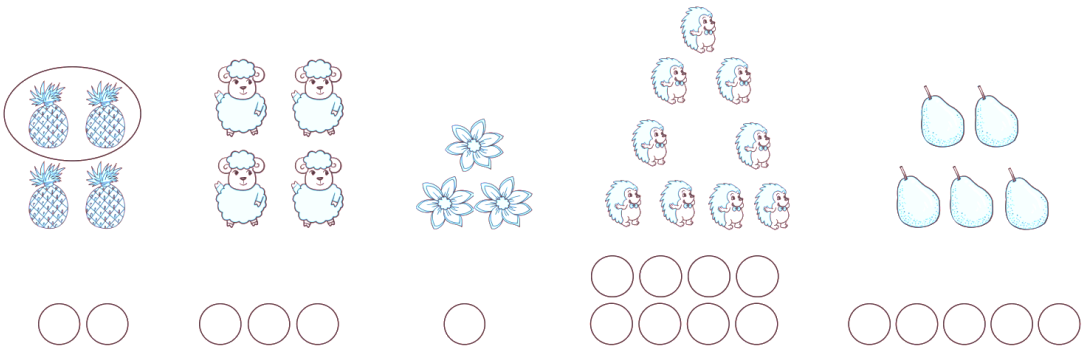

答案

一、

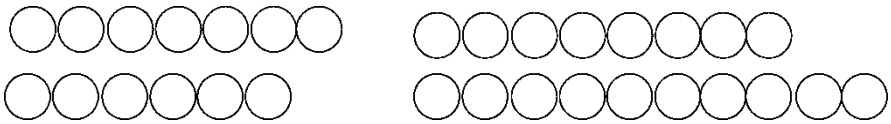

二、1.

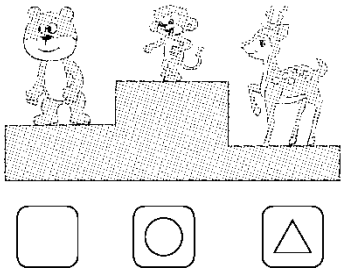

2.

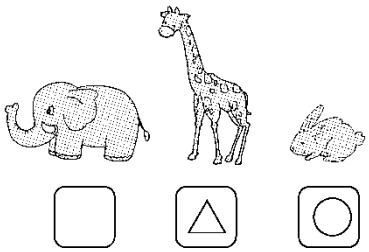

三、

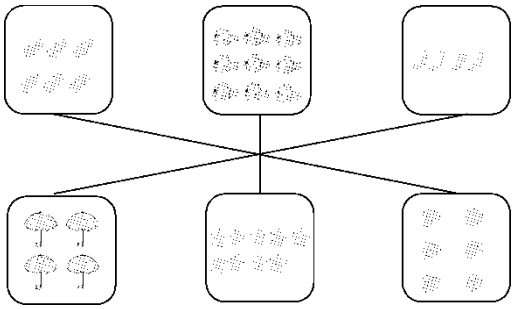

四、1.

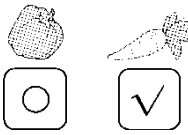

2.

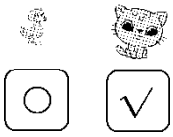

五、

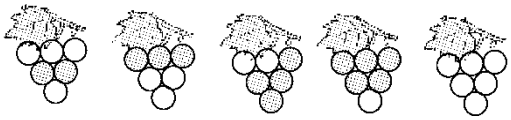

【点拨】○的涂色个数与△的个数互相对应就可以。

六、

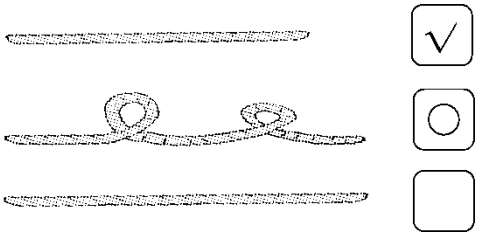

【点拨】注意看清题目要求，不要把“○”和“√”画反了。

七、 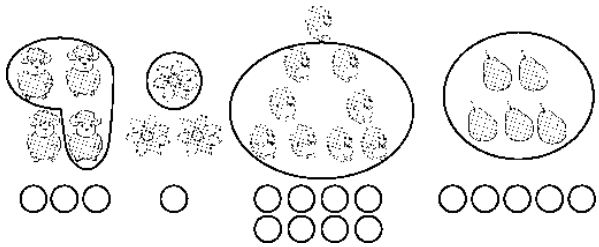